Exercise 6

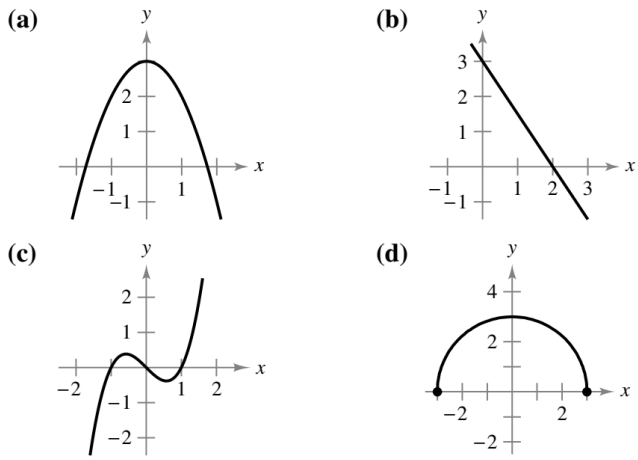

In Exercises 3–6, match the equation with its graph. [The graphs are labeled (a), (b), (c), and (d).]

$$y = x^3 - x$$

Solution

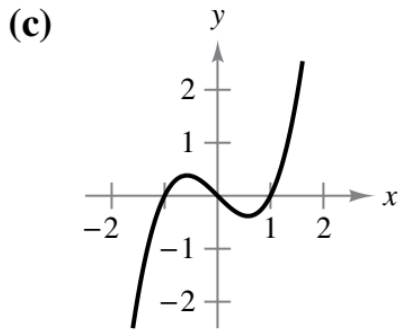

This is a cubic equation.